Wie viele?

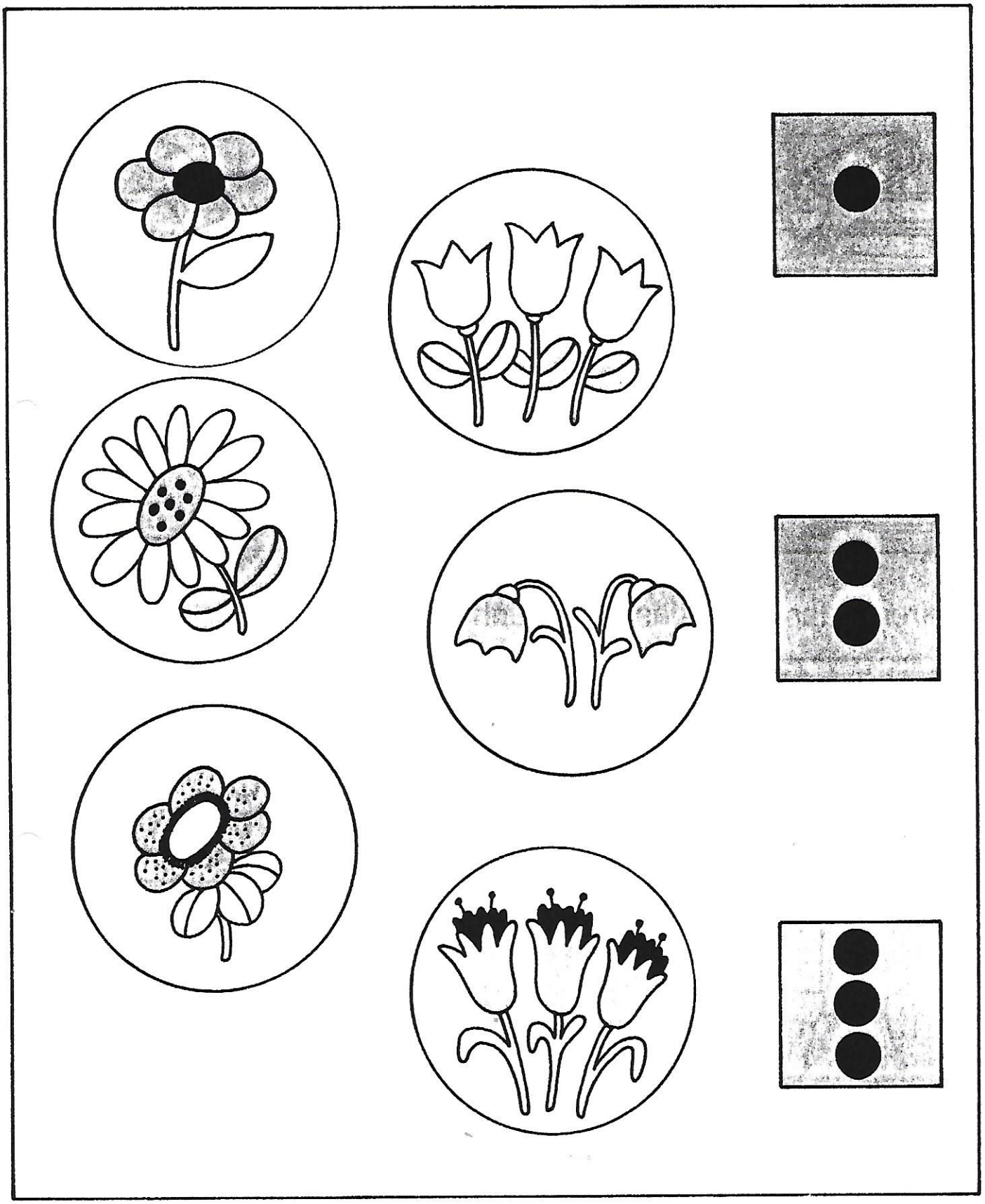

Zähle die Blumen und verbinde sie mit der richtigen Anzahl von Punkten.

Lernziel: Eine Anzahl von Gegenständen der richtigen Anzahl von Punkten zuordnen.